St John of Jerusalem
Church of England Primary School

# YEAR 5
# Key Objectives

Before children leave year 5 they should be able to ...

## Counting

Count in powers of ten up to one million

**One hundred = 10 x 10 = $10^2$**
**One thousand = 10 x 10 x 10 = $10^3$**

How would you write one million?

Count forwards and backwards with positive and negative whole numbers including through zero

**Continue the number sequence:**

-165 -115 -65 -15 [ ]

95 65 35 5 [ ]

## Place Value

Read, write, compare and order numbers up to one million (knowing value of each digit)

**Order these numbers:**

328,164 328,614 328,416

[ ] [ ] [ ]

smallest largest

Read Roman numerals to 1000 (M) and recognise years written in Roman numerals

**What number do these Roman numerals represent?**

XXXIII = [ ]

LXXVI = [ ]

## Ways to help your child

- Look out for Roman numeral on clocks and read the time.
- Read the Roman numeral dates on the end of BBC television programmes.
- Take the numbers on two buses, rearrange the digits to make the biggest and smallest number e.g. 242 and 56 becomes 65422.

## Addition and Subtraction

Add and subtract whole and decimal numbers of more than 4 digits with regrouping (using the column method)

**Use formal written methods to complete:**

8000 - 4680 = 806050 - 314783 =

## Multiplication and Division

Identify factors and multiples, finding all factor pairs and common factors

**Write two more factor pairs for 40:**

1 x 40 [ ] [ ]

**Write four common factors of 36 and 48:**

[ ] [ ] [ ] [ ]

Solve multiplication and division problems using factors, multiples, scaling, squares and cubes

**Mr Sprout, the greengrocer, ordered a box of carrots to sell in his shop. The box contained $8^3$ carrots.**
How many carrots did he order?

Know and use prime numbers, prime factors and composite numbers (with rapid recall of primes to 19)

**Sort the numbers:**

6 3 16 23 17 54 84 97

| PRIME | COMPOSITE (NON-PRIME) |
|---|---|
| | |

## Ways to help your child

- Practise recall of prime numbers.
- Give your child a number and challenge them to tell you the factor pairs.

## Fractions

Read, write and compare decimal numbers, fractions and percentages

**Sort these fractions:**

$\frac{6}{10}$ $\frac{3}{8}$ $\frac{1}{2}$ $\frac{5}{6}$

smallest ____ largest

Know the percentage and decimal equivalent of: 1/2, 1/4, 1/5, 2/5, 4/5 and fractions with denominator of 10 or 25

**Complete the table of percentages, decimals and fractions.**

| | | |
|---|---|---|
| 25% | $\frac{25}{100}$ | |
| | $\frac{38}{100}$ | |
| | | 0.55 |

Add and subtract proper fractions with denominators that are multiples and multiply mixed number fractions by whole numbers

**Complete the fraction calculations:**

$\frac{1}{3} + \frac{2}{6} = \frac{\square}{6} + \frac{2}{6} = \frac{\square}{6}$

$\frac{8}{9} - \frac{10}{18} = \frac{6}{9} - \frac{\square}{9} = \frac{\square}{9}$

## Position and Direction

Identify, describe and represent the position of a shape following a reflection or translation

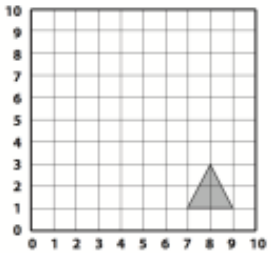

**Translate this triangle 3 units left and 6 units up. Draw the new triangle location on the grid.**

## Measurement

Measure and calculate the perimeter and area of composite rectilinear shapes understanding $cm^2$ and $m^2$ as cm/m squared

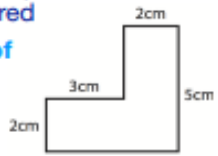

**Calculate the perimeter of this rectilinear shape:**

## Money

Solve problems involving converting money and calculating change

**Bobby has saved £6.47 in his piggy bank. His brother, Sam, has saved 6 times as much.**

How much more money does Sam have than Bobby?

## Time

Solve problems involving converting units of time, crossing from minutes to hours, involving days, weeks, months and years

**Lizzie started a sponsored walk at 10:20 am and finished at 4:30 pm.**

How long did she walk for?

**Convert the following units of time:**

6 minutes = ____ seconds

6 years 4 months = ____ months

5 hours 40 minutes = ____ minutes

## Ways to help your child

- Look at the TV guide, how long are two shows on for? If a film starts at 18:00 and finishes two and half hours later, what time will it be?
- Combine journey times e.g. bus (20 minutes) walking (45 minutes) - how long is that?

## Shape

Draw given angles and measure them in degrees

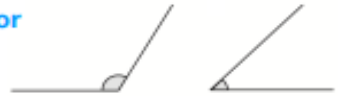

**Use a protractor to measure these angles**

Distinguish between regular and irregular polygons

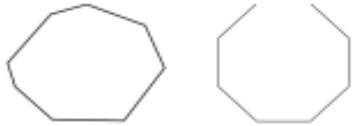

**What are the differences between these regular and irregular octagons?**

## Statistics

Complete, read and interpret information in tables, including timetables

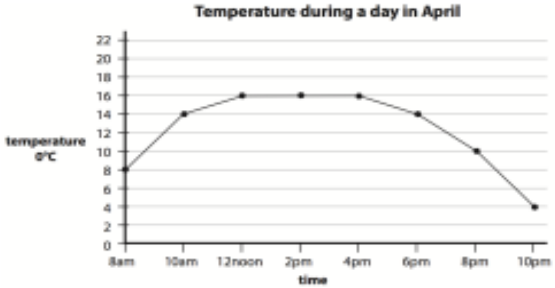


**Read the graph and answer these questions:**

What was the temperature at 3pm?

What do you think the temperature will be at midnight?

When was the sharpest rise in the temperature?

## Ways to help your child

- Look at BBC sports pages, read and analyse the data. What does the data tell you?